Faz as contas com ajuda dos dominós.

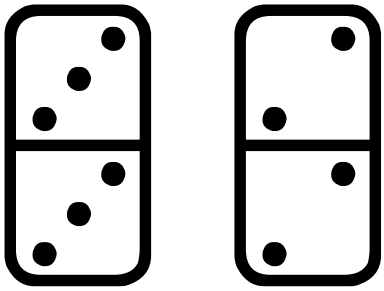

6 + _ =

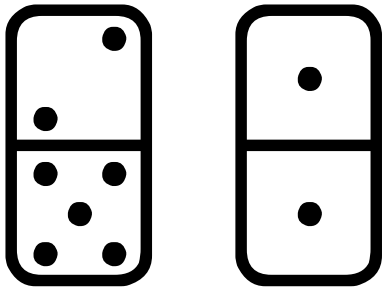

_ + _ = _

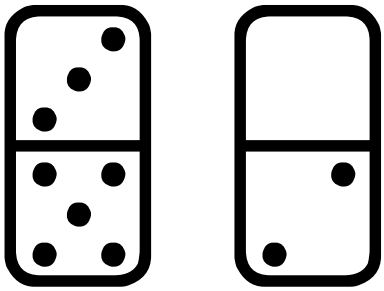

_ + _ =

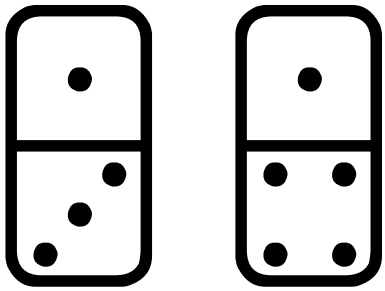

6 + _ = _

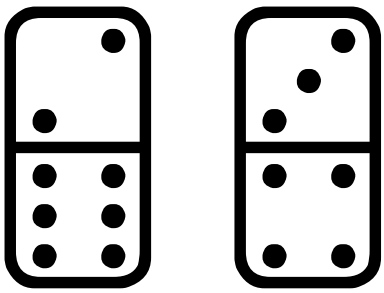

_ + _ = _

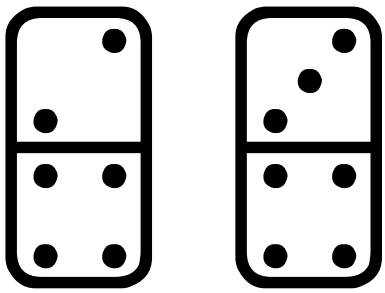

_ + _ =