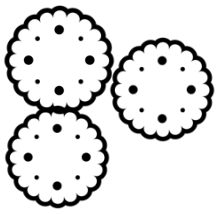

O MONSTRO DAS BOLACHAS

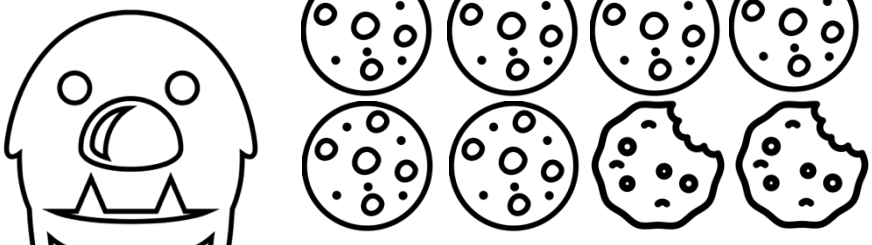

☐ - ☐ = ☐

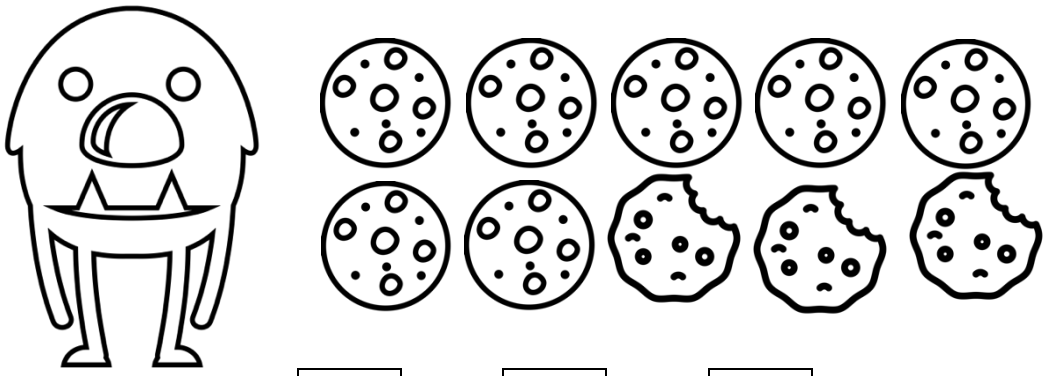

☐ - ☐ = ☐

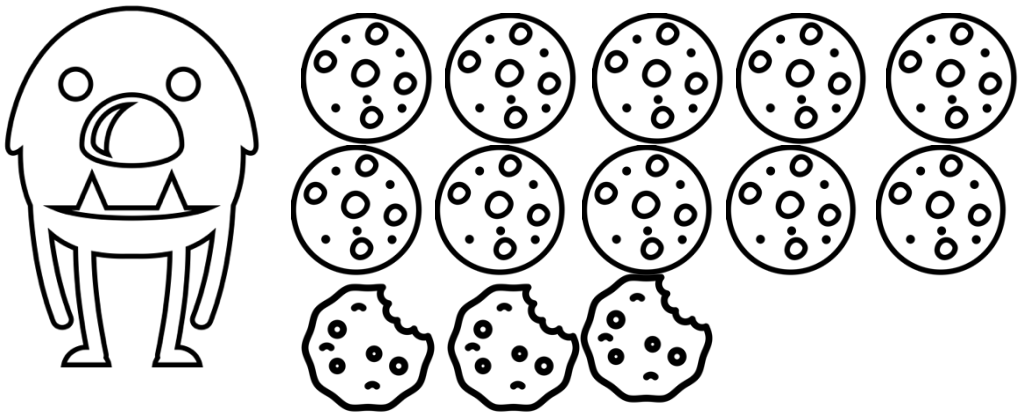

☐ - ☐ = ☐